Name: _____

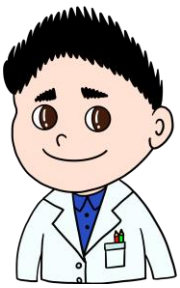

Time

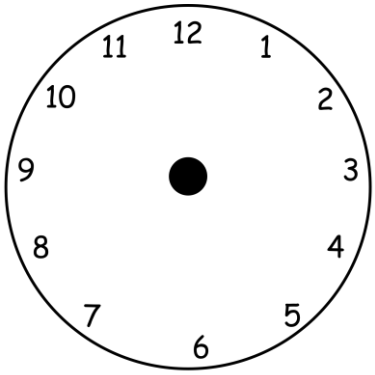

Draw the time on each clock.

2:

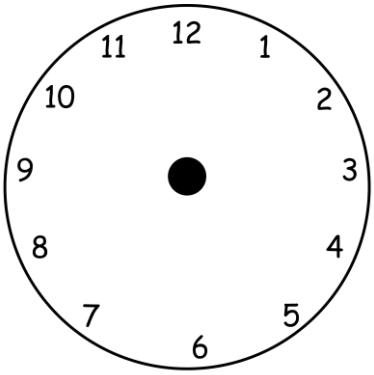

30pm

8:

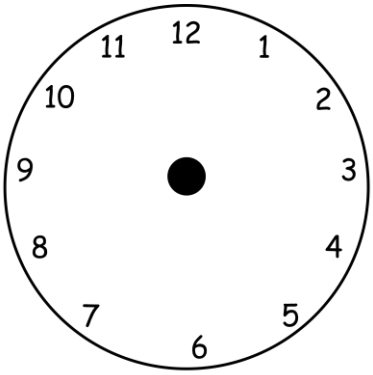

00pm

7:

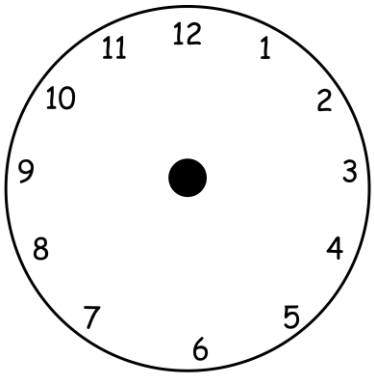

30am

1:

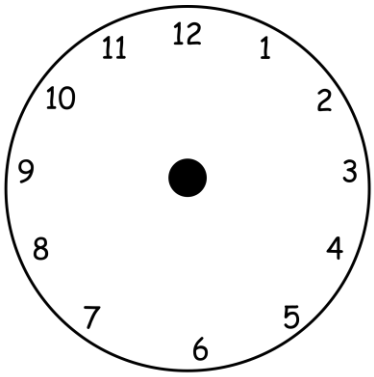

00am

4:

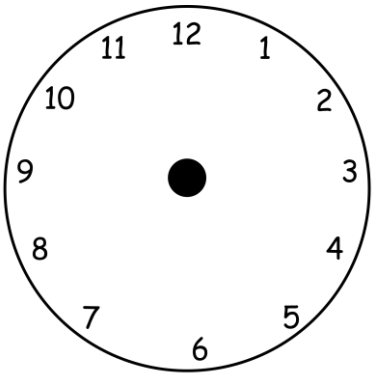

30pm

9:

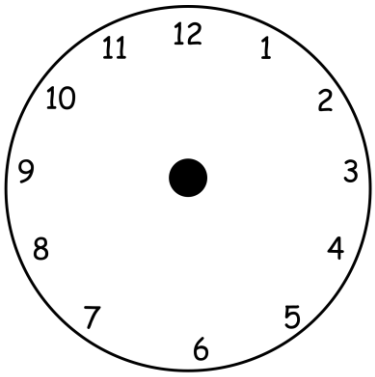

00pm

6:

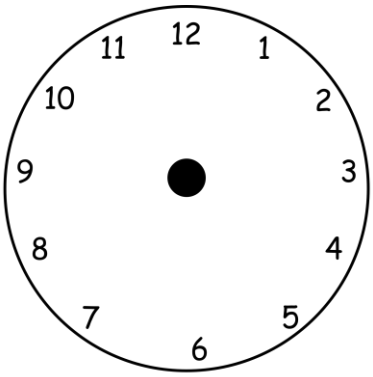

00pm

11:

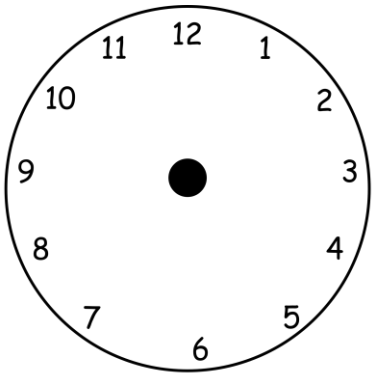

00am

10:30pm

Worksheet 1

© 2020 Slambo Resources

Slambo Resources

Answers

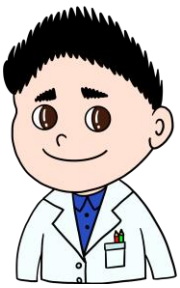

Time

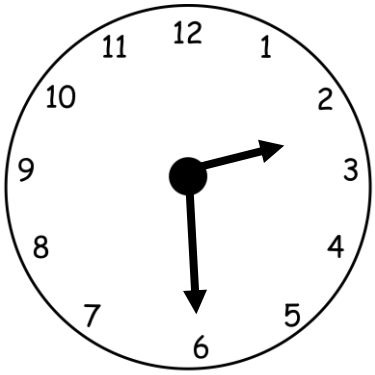

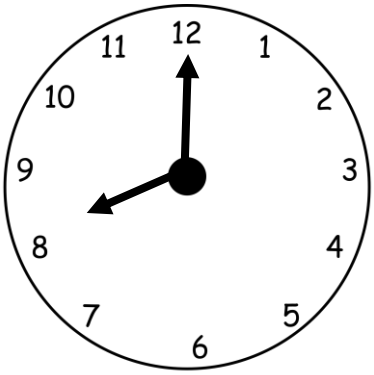

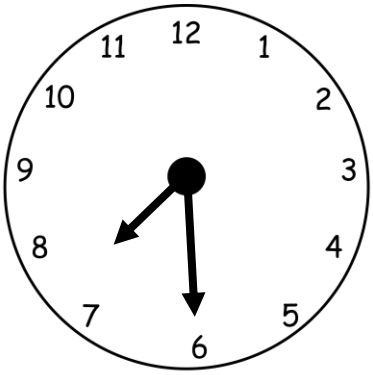

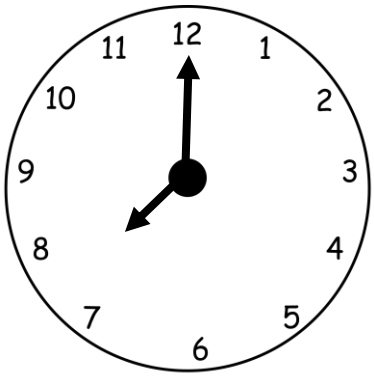

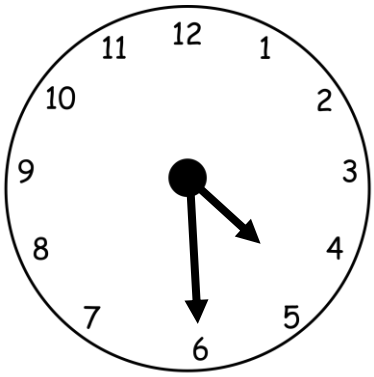

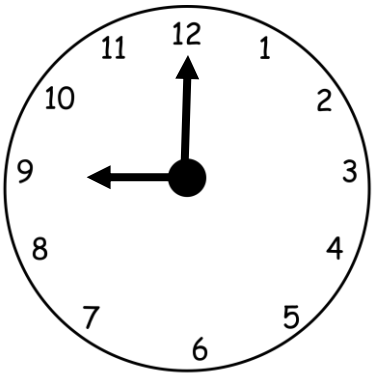

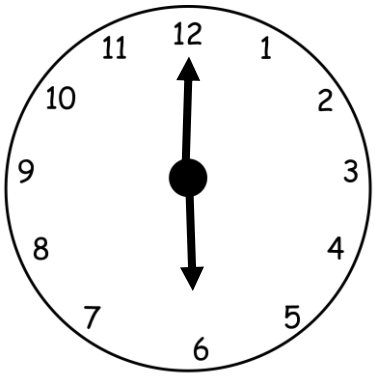

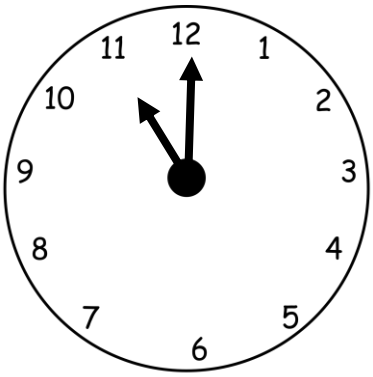

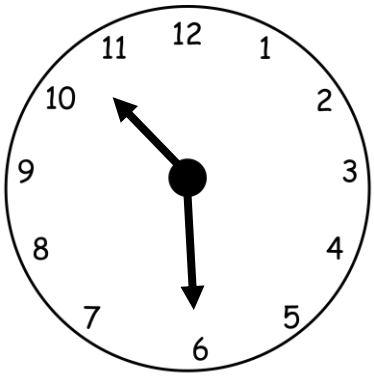

Draw the time on each clock.

2:30pm

8:00pm

7:30am

1:00am

4:30pm

9:00pm

6:00pm

11:00am

10:30pm

Worksheet 1

© 2020 Slambo Resources