Name: _____

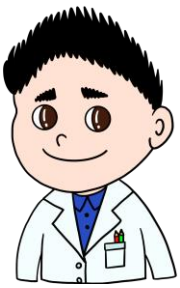

Time

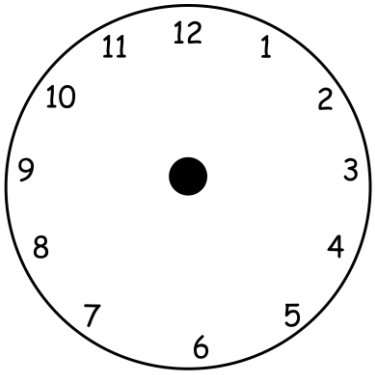

Draw the time on each clock.

9:

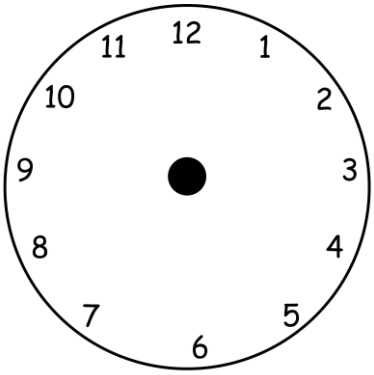

00am

3:

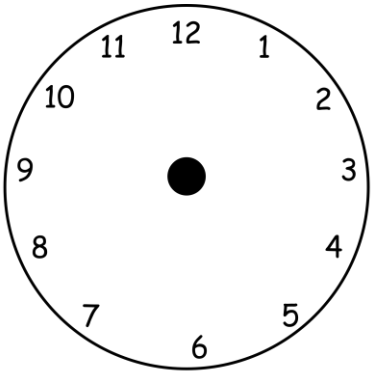

30pm

11:

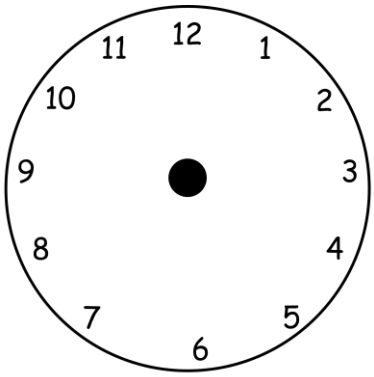

30pm

3:

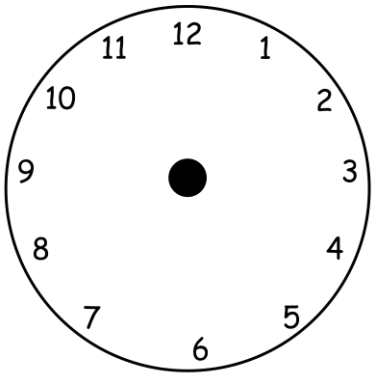

00pm

8:

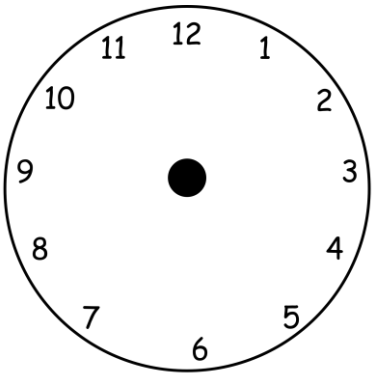

00pm

2:

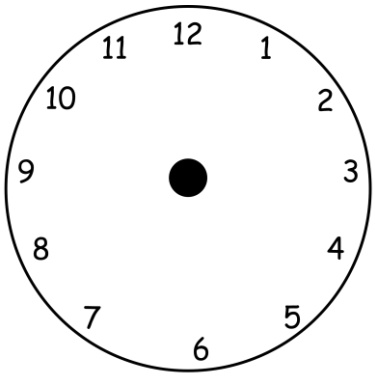

30am

7:

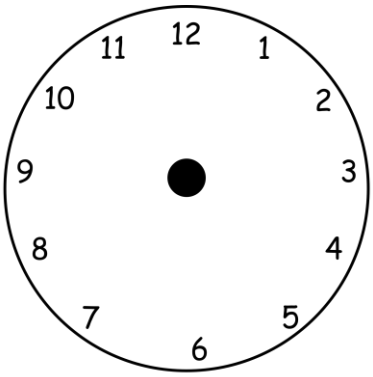

30pm

1:

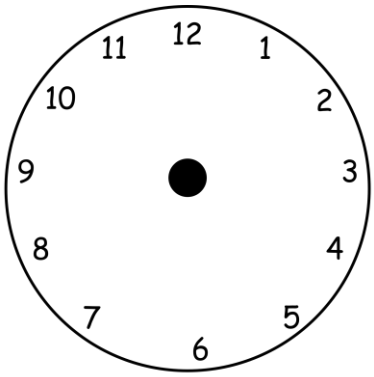

00am

5:30am

Worksheet 2

© 2020 Slambo Resources

Slambo Resources

Answers

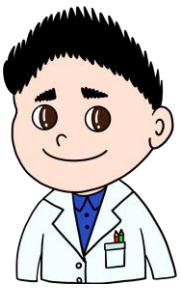

Time

Draw the time on each clock.

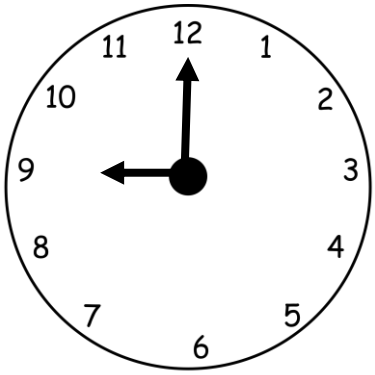

9:00am

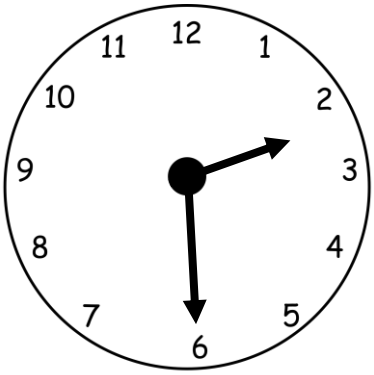

3:30pm

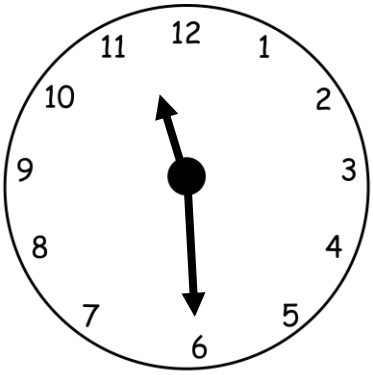

11:30pm

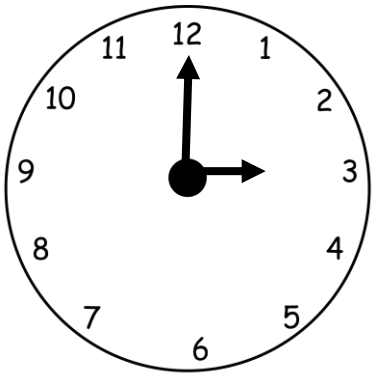

3:00pm

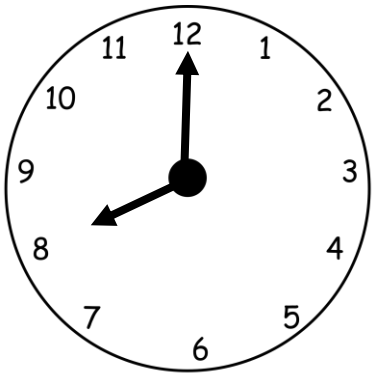

8:00pm

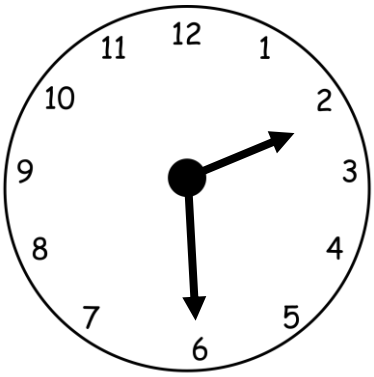

2:30am

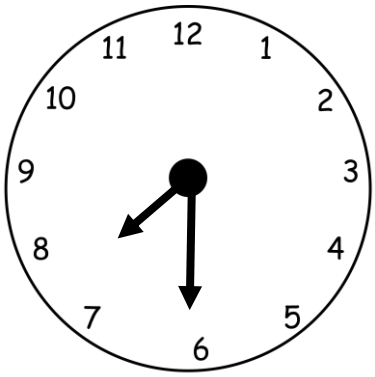

7:30pm

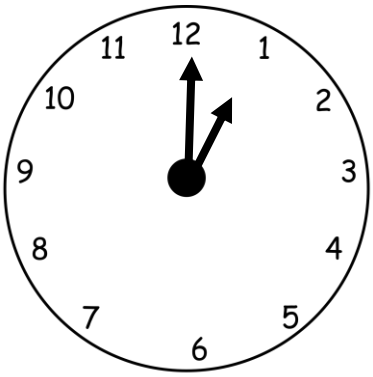

1:00am

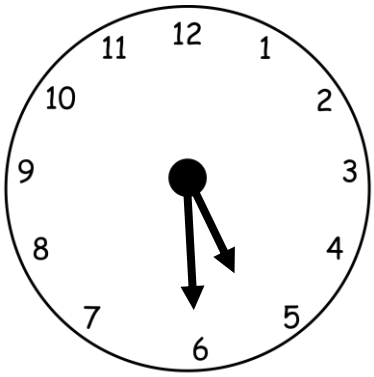

5:30am

Worksheet 2

© 2020 Slambo Resources