Slambo Resources

Name: _____

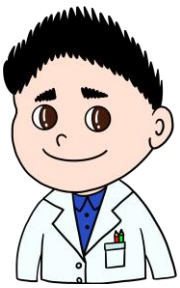

Time

Draw the time on each clock.

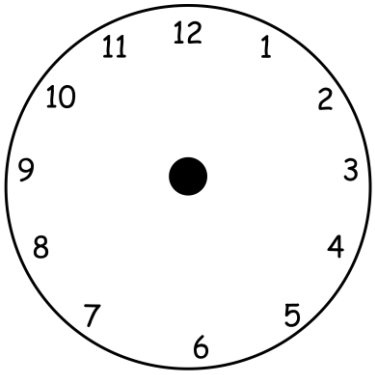

6:

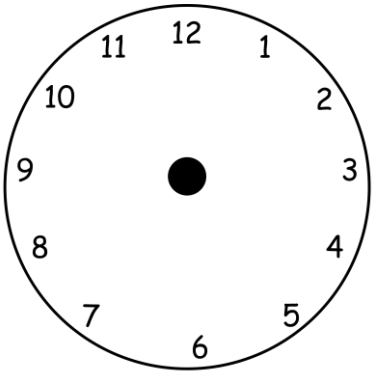

15am

7:

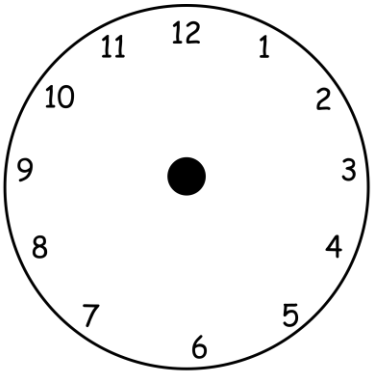

40pm

9:

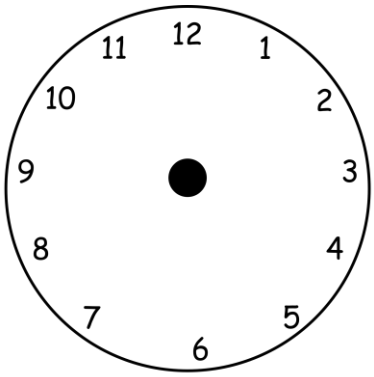

10am

4:

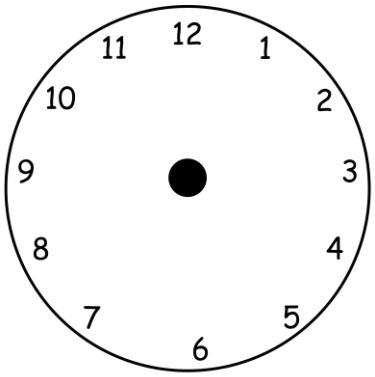

00pm

2:

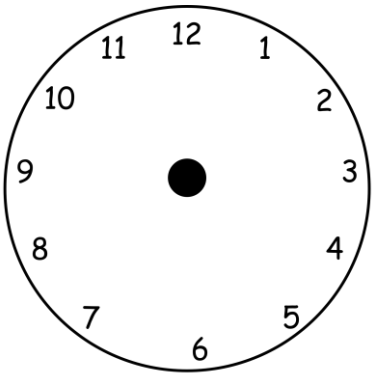

30pm

11:

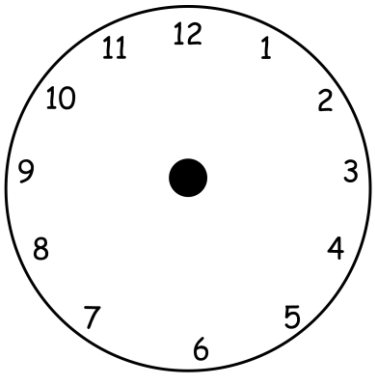

25am

5:

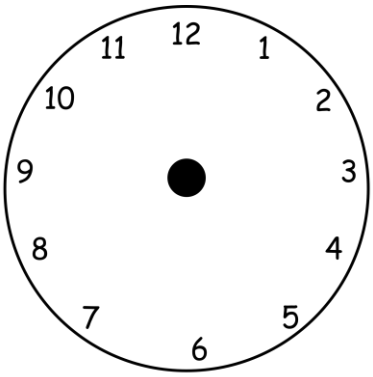

50pm

7:

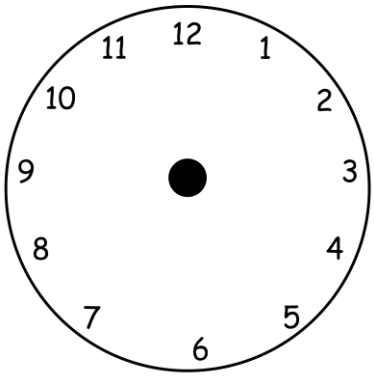

45am

8:20pm

Worksheet 1

© 2020 Slambo Resources

Slambo Resources

Answers

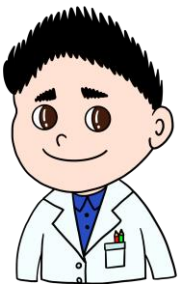

Time

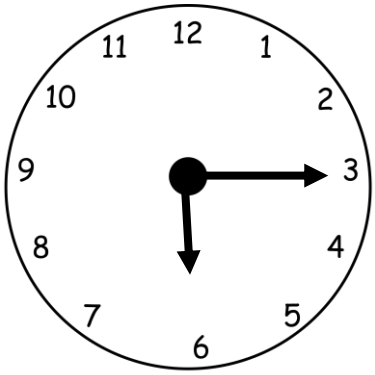

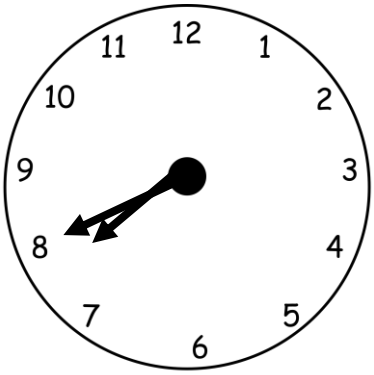

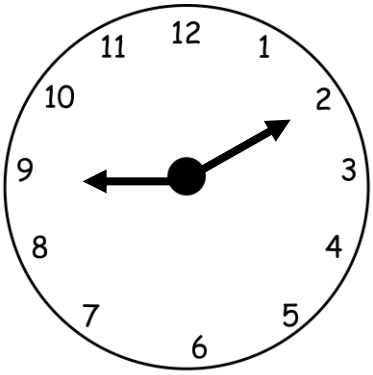

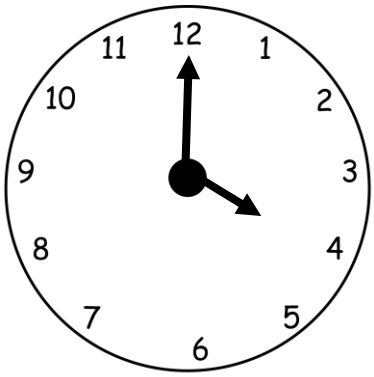

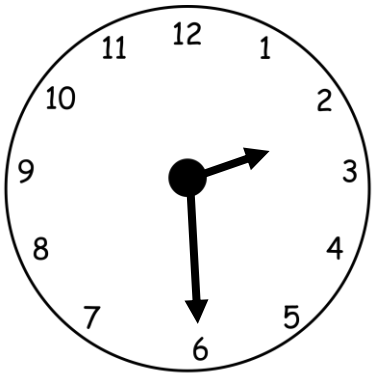

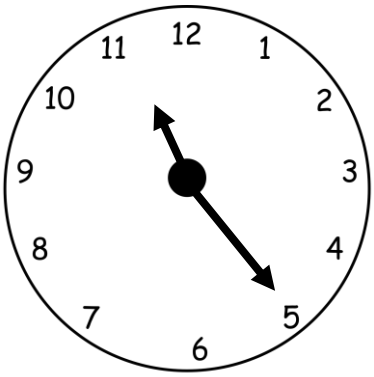

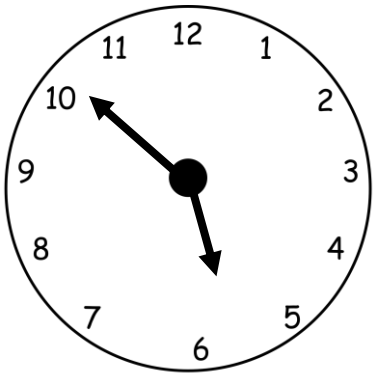

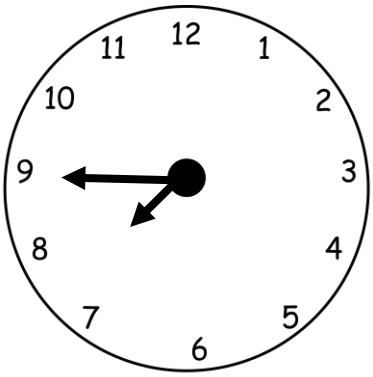

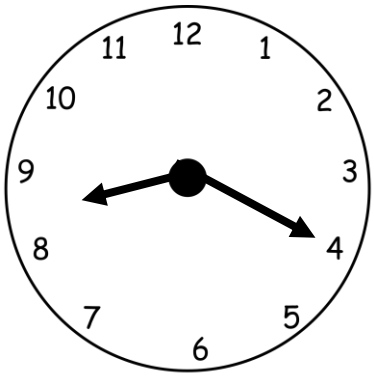

Draw the time on each clock.

6:15am

7:40pm

9:10am

4:00pm

2:30pm

11:25am

5:50pm

7:45am

8:20pm

Worksheet 1

© 2020 Slambo Resources