Slambo Resources

Name:_____

Counting

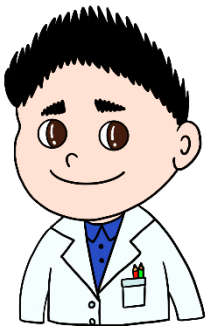

Count the objects and circle.

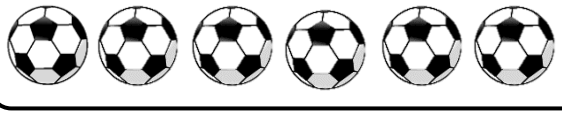

8 6 5

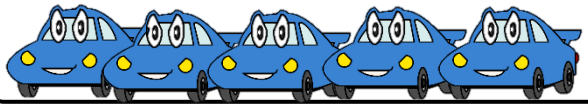

5 3 4

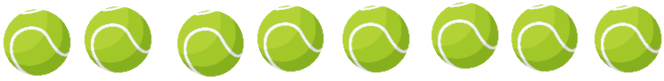

9 4 8

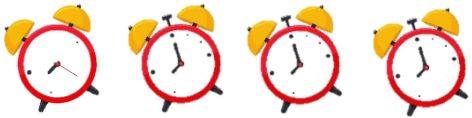

4 8 1

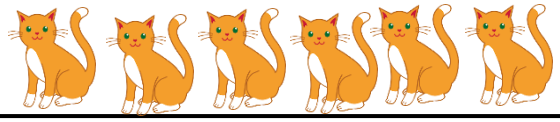

4 6 5

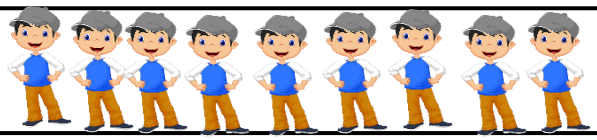

9 5 7

© 2020 Slambo Resources

Slambo Resources

Answer Sheet_____

Counting

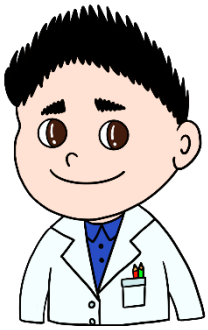

Count the objects and circle.

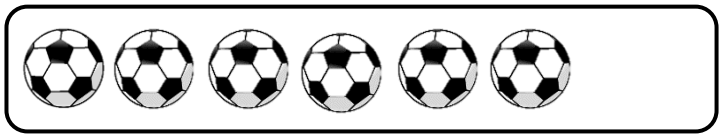

8 6 5

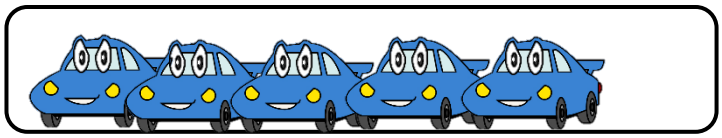

5 3 4

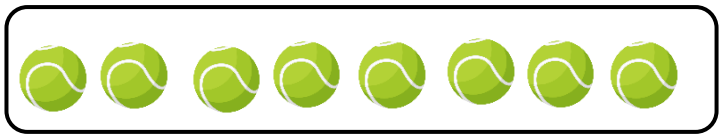

9 4 8

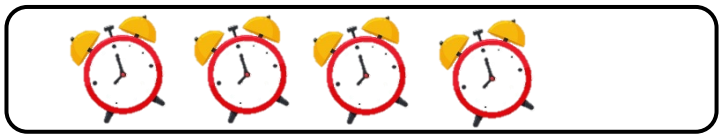

4 8 1

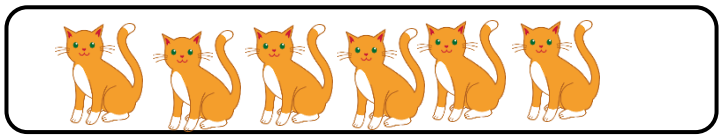

4 6 5

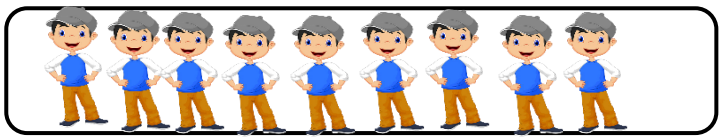

9 5 7

© 2020 Slambo Resources