Name:_____

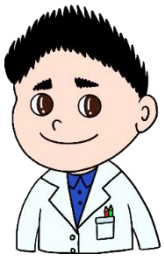

Money

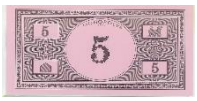

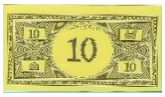

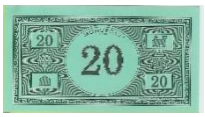

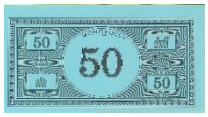

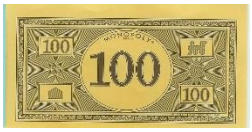

Subtract the following money!

$5 **$10** **$20** **$50** **$100**

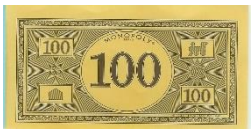 - 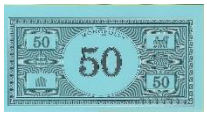

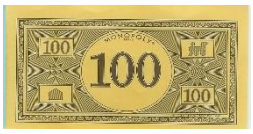 - 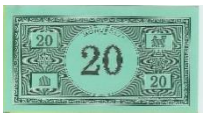

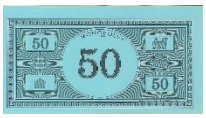 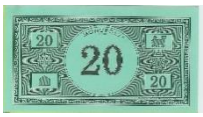 - 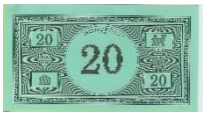

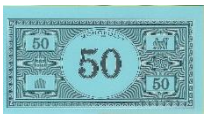 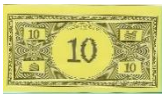 - 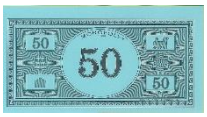

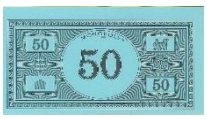 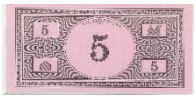 - 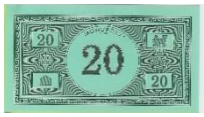

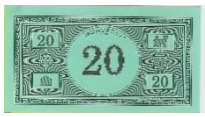 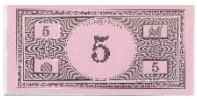 - 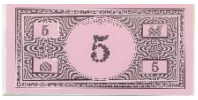

Slambo Resources

© 2020 Slambo Resources

Answer Sheet

Money

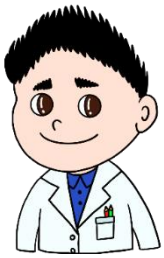

Subtract the following money!

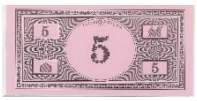
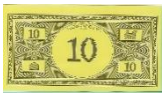
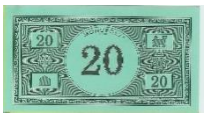
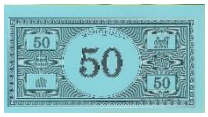
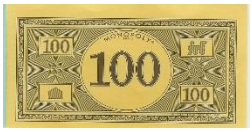

$5 **$10** **$20** **$50** **$100**

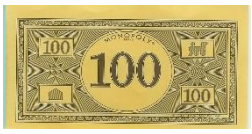
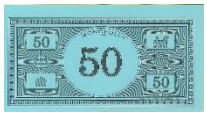

- **$50**

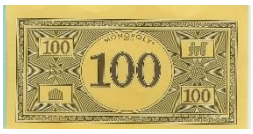
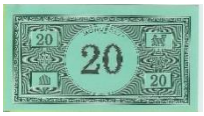

- **$80**

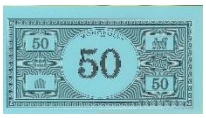
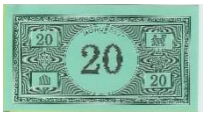
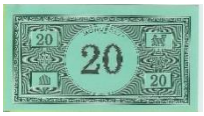

- **$50**

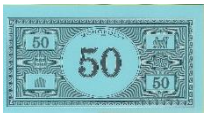
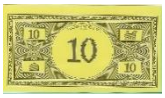
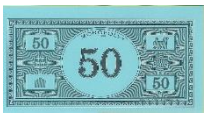

- **$10**

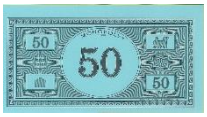
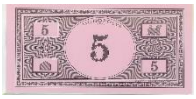
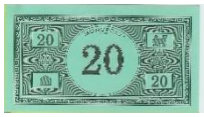

- **$35**

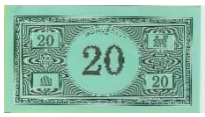
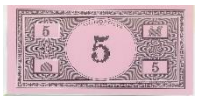
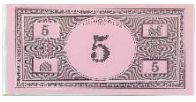

- **$20**

Slambo Resources

© 2020 Slambo Resources