Name:_____

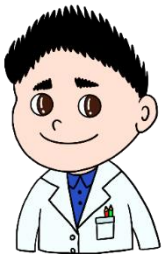

Fractions

What fraction of the shape is shaded?

1. 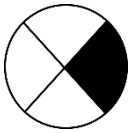 ____

2. 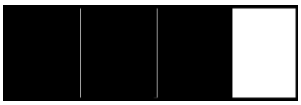 ____

3. 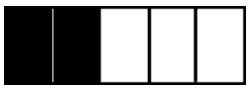 ____

4. 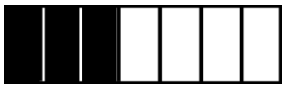 ____

5. 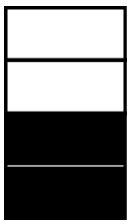 ____

6. 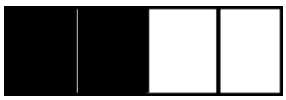 ____

7. 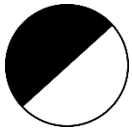 ____

8. 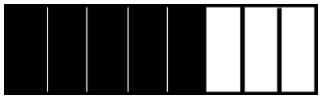 ____

9. 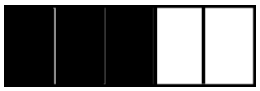 ____

10. 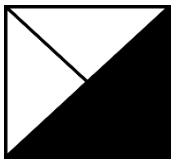 ____

11. 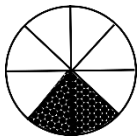 ____

12. 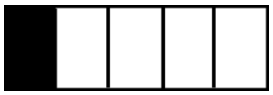 ____

Slambo Resources

© 2020 Slambo Resources

Answer Sheet

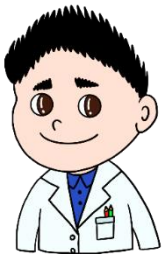

Fractions

What fraction of the shape is shaded?

1. 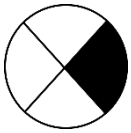 $\frac{1}{4}$

2. 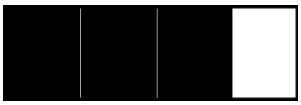 $\frac{3}{4}$

3. 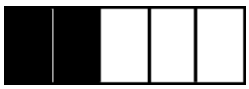 $\frac{2}{5}$

4. 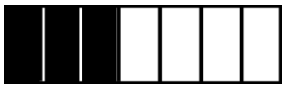 $\frac{3}{7}$

5. 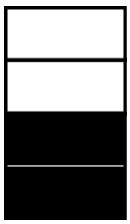 $\frac{2}{4}$

6. 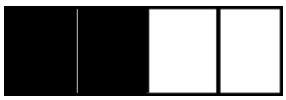 $\frac{2}{4}$

7. 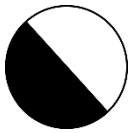 $\frac{1}{2}$

8. 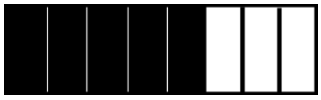 $\frac{5}{8}$

9. 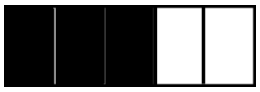 $\frac{3}{5}$

10. 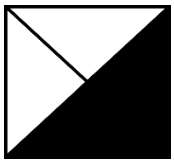 $\frac{2}{4}$

11. 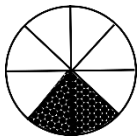 $\frac{2}{8}$

12. 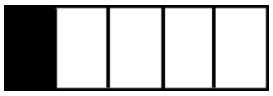 $\frac{1}{5}$

Slambo Resources

© 2020 Slambo Resources