Name:_____

Area & Perimeter

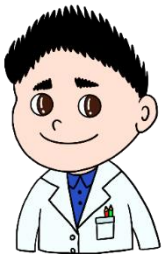

Solve the equations.

1.

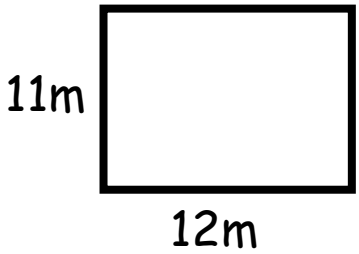

Area _____

Perimeter _____

2.

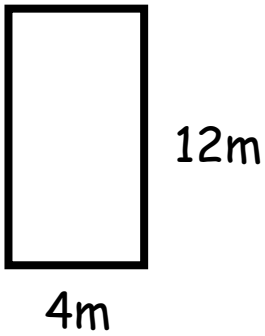

Area _____

Perimeter _____

3.

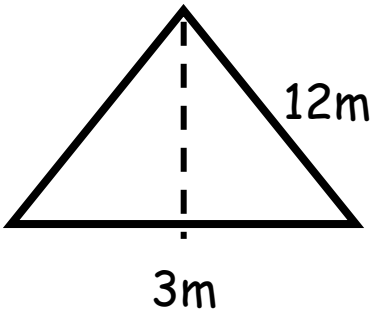

Area _____

4.

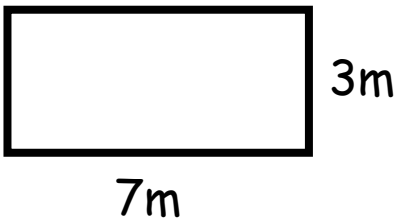

Area _____

Perimeter _____

5.

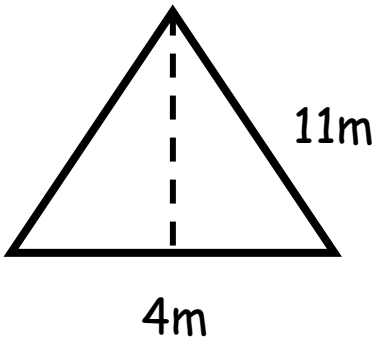

Area _____

6.

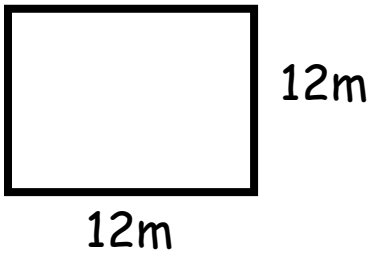

Area _____

Perimeter _____

Slambo Resources

© 2020 Slambo Resources

Answer sheet

Area & Perimeter

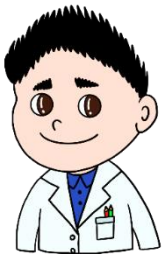

Solve the equations.

1.

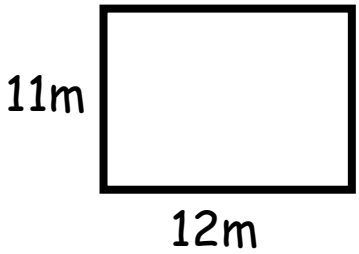

Area = $121m^2$

Perimeter = 46m

2.

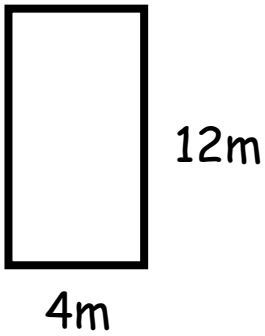

Area = $48m^2$

Perimeter = 32m

3.

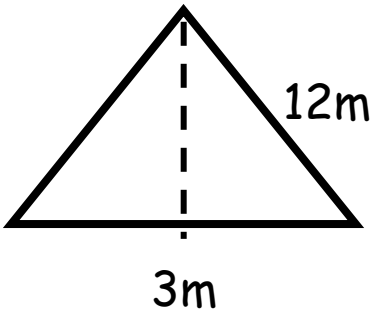

Area = $36m^2$

4.

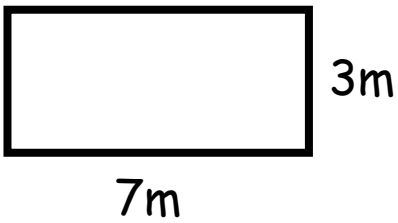

Area = $21m^2$

Perimeter = 20m

5.

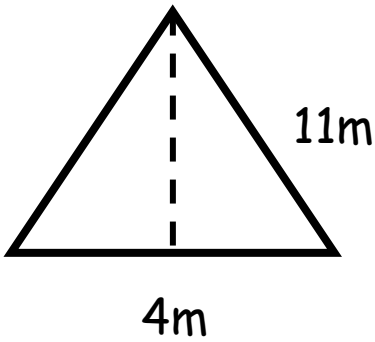

Area = $22m^2$

6.

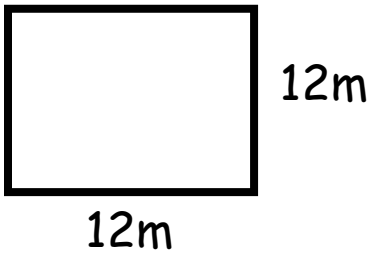

Area = $144m^2$

Perimeter = 48m

Slambo Resources

© 2020 Slambo Resources