Name:_____

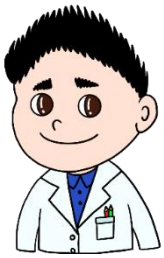

Volume

Find the volume of each shape by counting the cubes.

1.

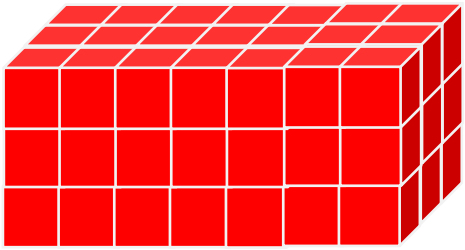

_____

2.

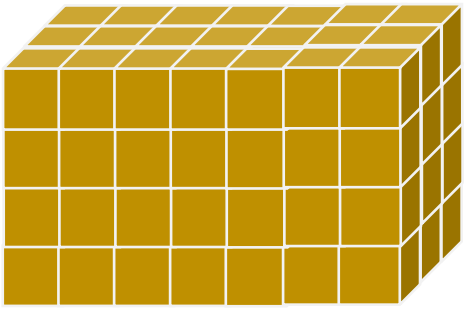

_____

3.

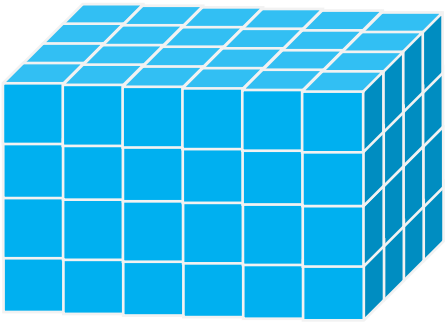

_____

4.

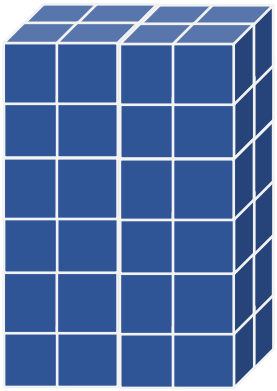

_____

5.

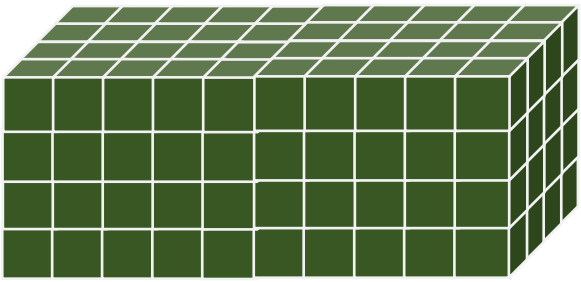

_____

6.

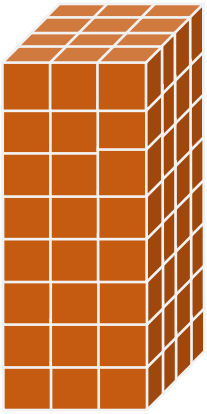

_____

Slambo Resources

© 2020 Slambo Resources

Answer Sheet

Volume

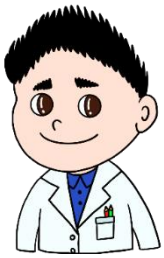

Find the volume of each shape by counting the cubes.

1.

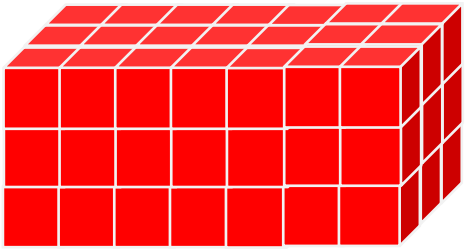

63

2.

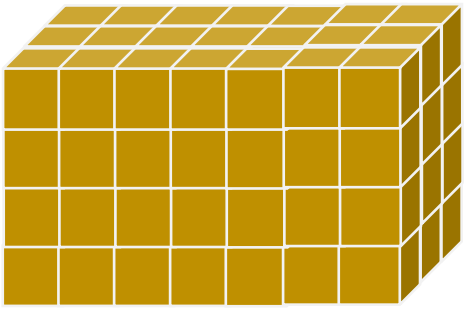

84

3.

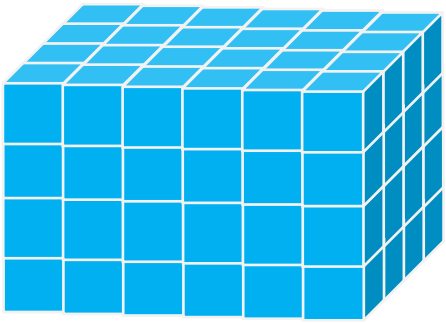

96

4.

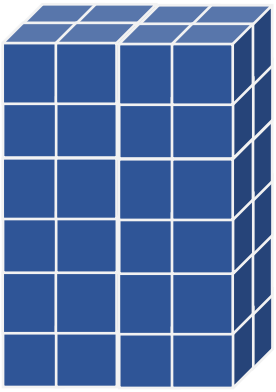

48

5.

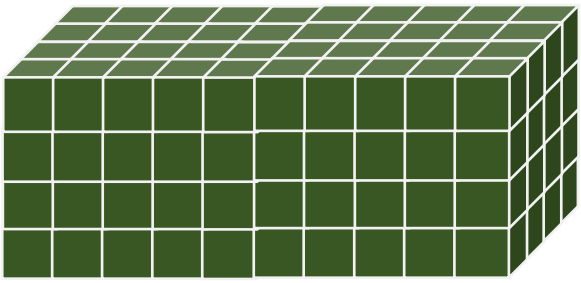

160

6.

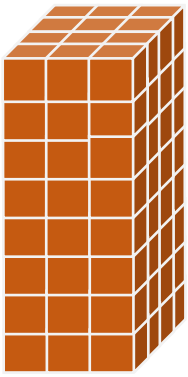

96

Slambo Resources

© 2020 Slambo Resources