Name:_____

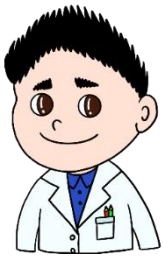

Volume

Find the volume of each shape by counting the cubes.

1.

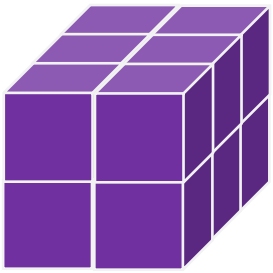

_____

2.

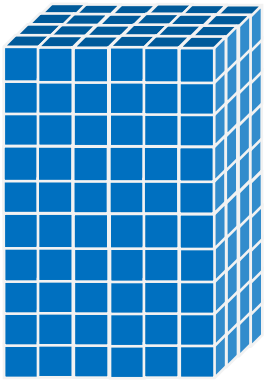

_____

3.

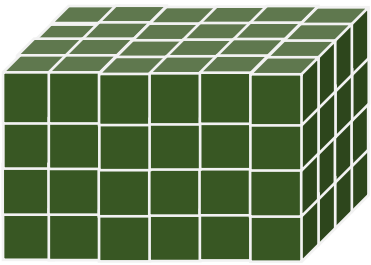

_____

4.

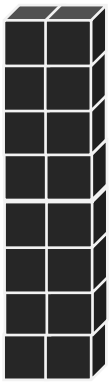

_____

5.

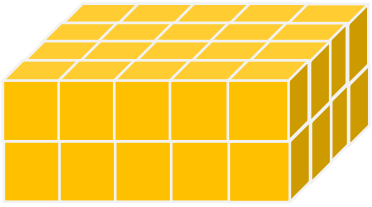

_____

6.

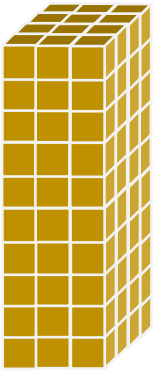

_____

Slambo Resources

© 2020 Slambo Resources

Answer Sheet

Volume

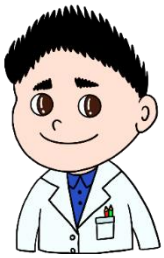

Find the volume of each shape by counting the cubes.

1.

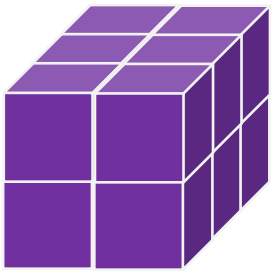

12

2.

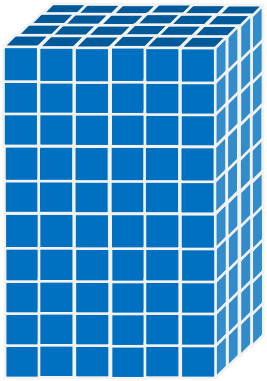

240

3.

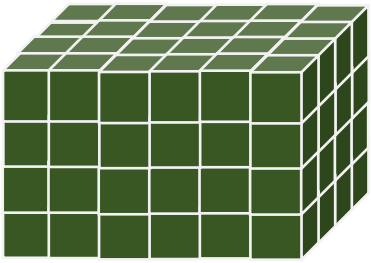

96

4.

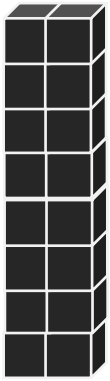

16

5.

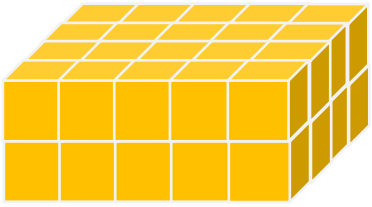

40

6.

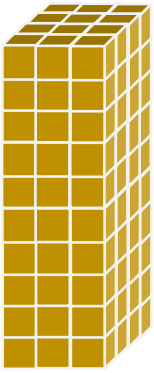

120

Slambo Resources

© 2020 Slambo Resources